Chemistry 2202 Organic WS 3:
Naming Alkanes

Name: _____

Structure	Name
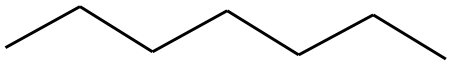	
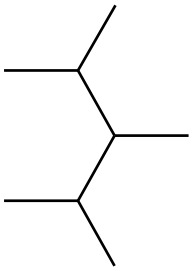	
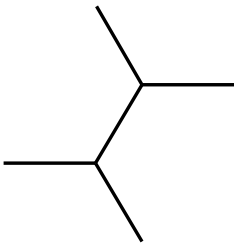	
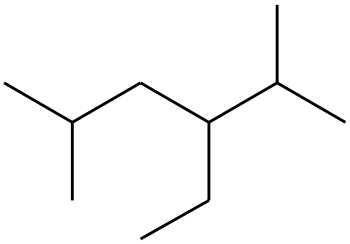	
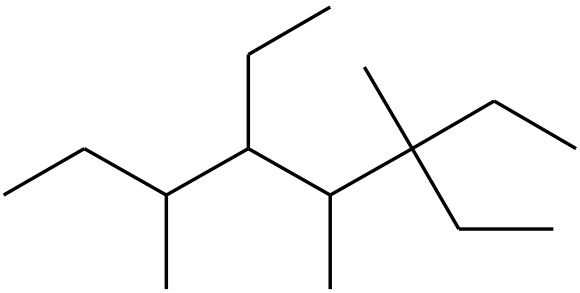	

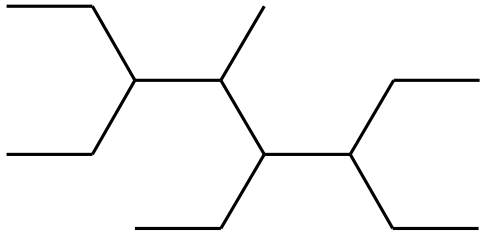	
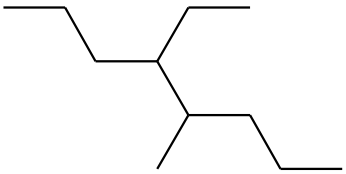	
	3-ethyl-2,2-dimethyloctane
	3-ethyl-3-methyl-4-propylheptane
	2,2,3,4,6-pentamethylnonane