Cycloalkanes/Cylcloalkenes Worksheet 6

Name:_____

INSTRUCTIONS: Complete the following chart.

	Structural Diagram	Name
1	line	cyclopentane
2	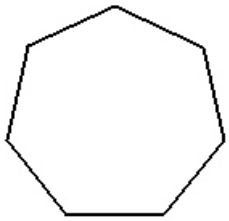	
3	condensed	propylcyclobutane
4	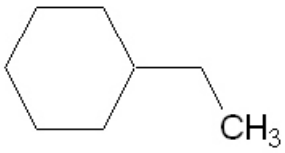	
5	skeleton	1.3-dimethylcyclohexane
6	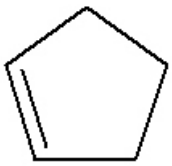	

7	line	cylcooctene
8	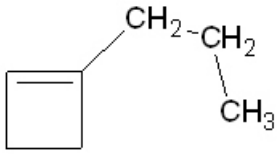	
9	condensed	4-ethylcyclopentene
10	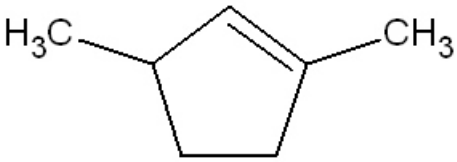	
11	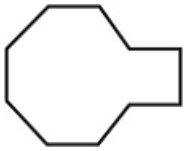	
12	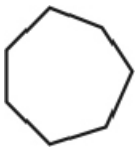	